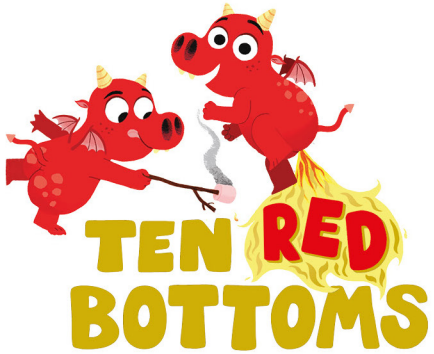


# Number Matching

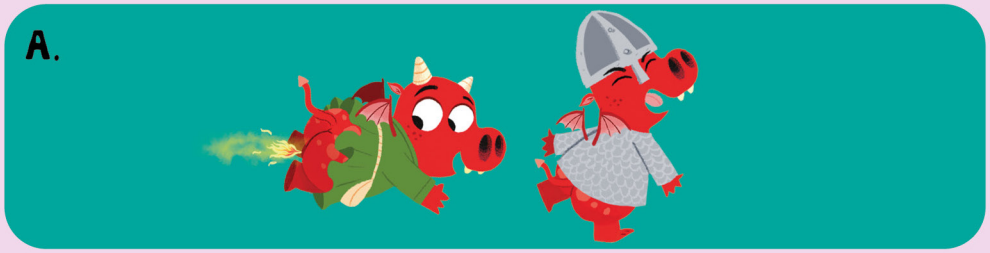

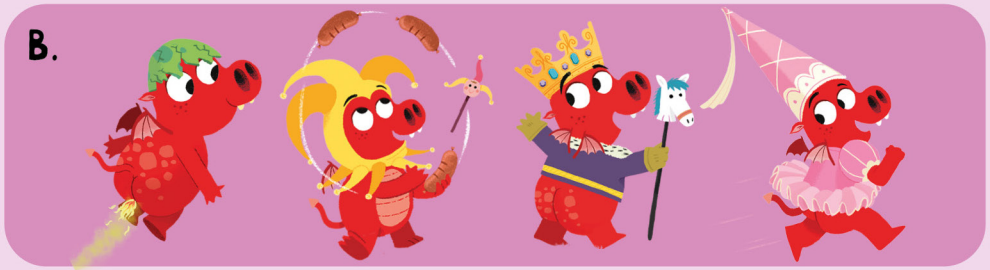

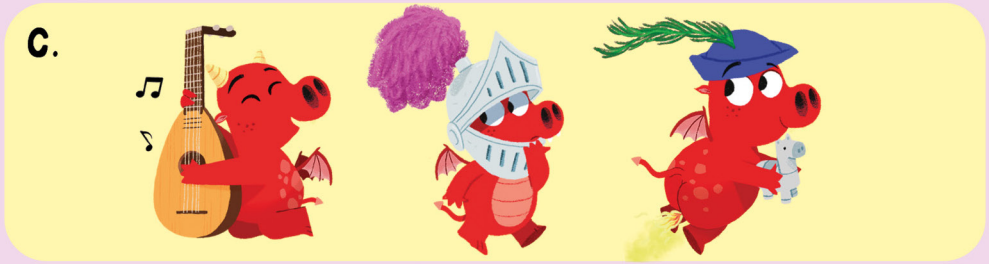

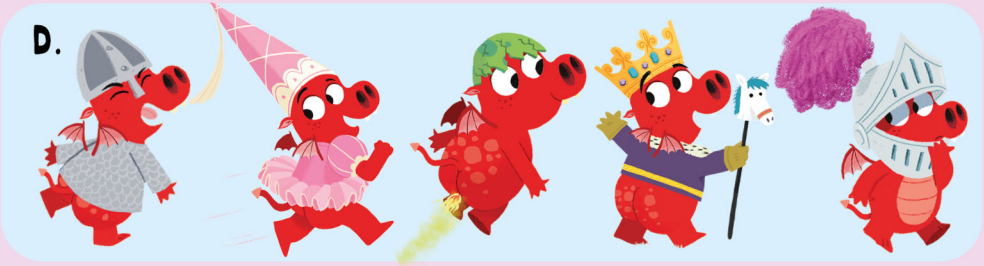

Draw lines to match the Red Bottoms to the right number.

3

2

5

4

**Answers**

A = 2
B = 4
C = 3
D = 5

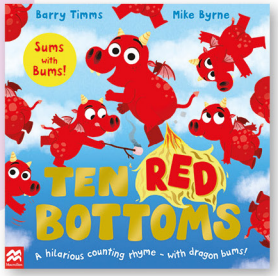


Macmillan

*Ten Red Bottoms* © Barry Timms and Mike Byrne, 2025 – Macmillan Children's Books

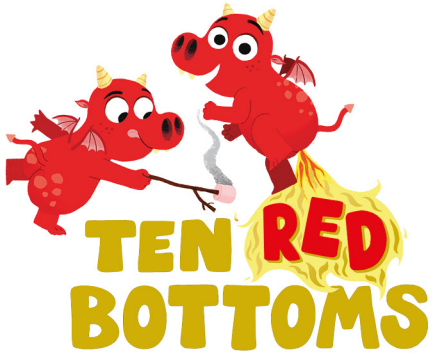


# Silly Sums

Help the cheeky dragons add up.
Write your answers in the fiery clouds!

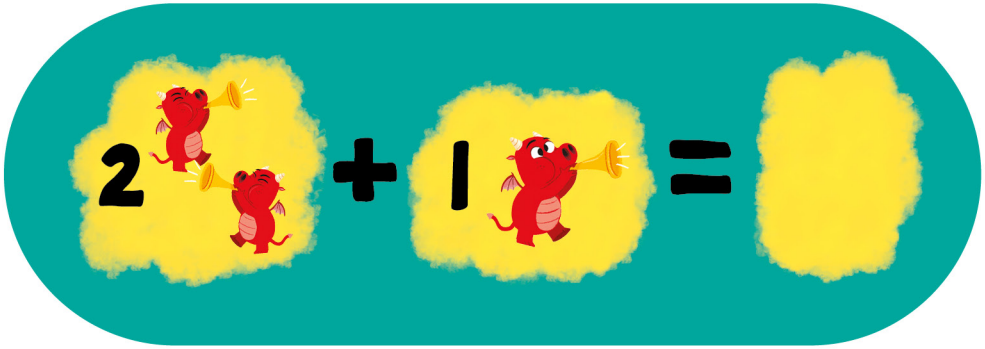

A. How many dragons are playing trumpets?

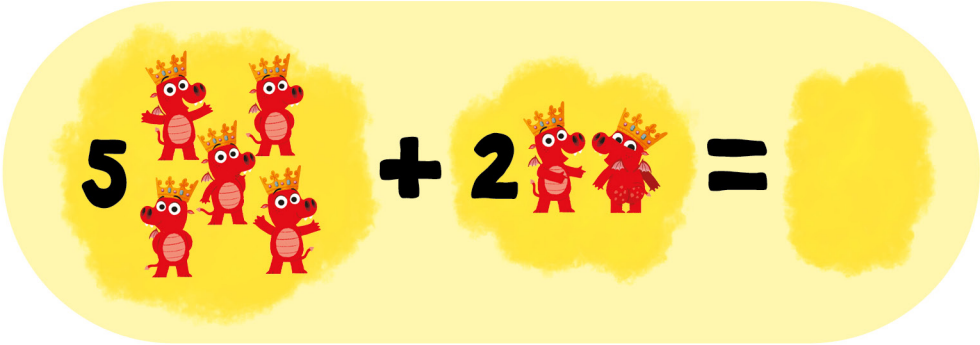

C. How many dragons are wearing crowns?

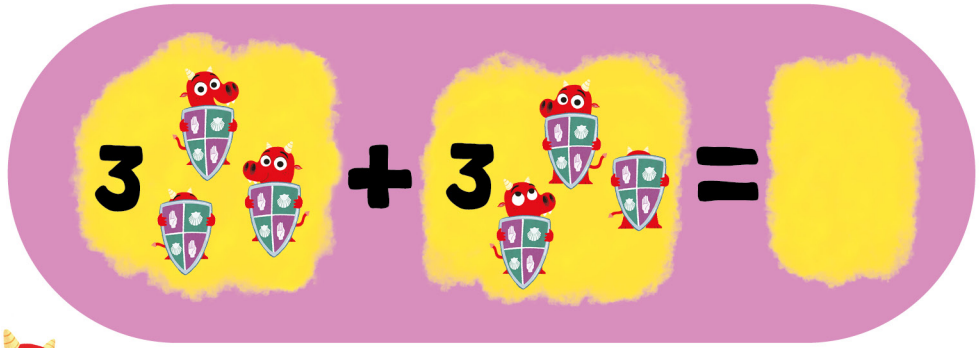

B. How many dragons are carrying shields?

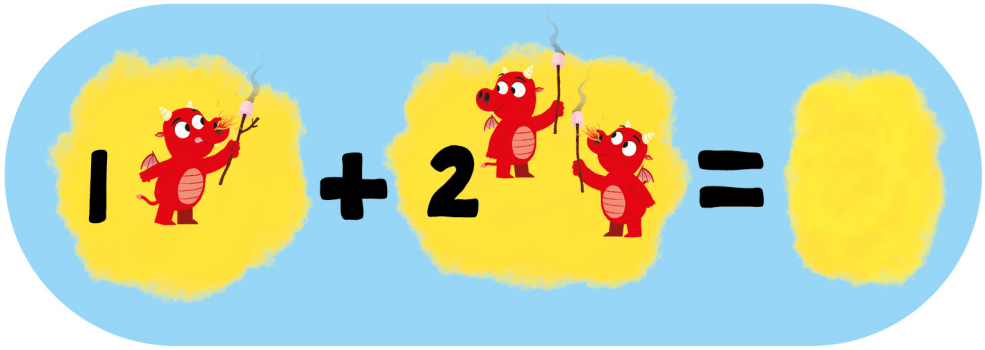

D. How many dragons are toasting marshmallows?

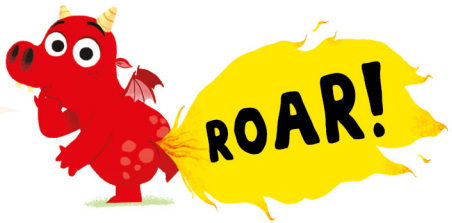

Amazing - what a champion!
You got a super score. The ten RED BUMS applaud you with a dragon bottom . . .

**Answers**

A = 3
B = 6
C = 7
D = 3

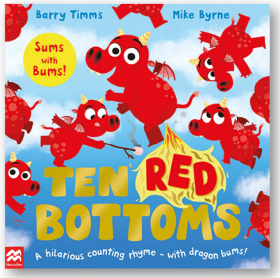


Macmillan

*Ten Red Bottoms* © Barry Timms and Mike Byrne, 2025 – Macmillan Children's Books